What Tools Do I Have?

a.

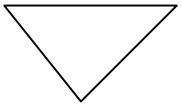

Three sides

b.

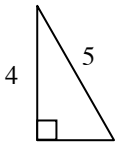

A right angle and two sides

c.

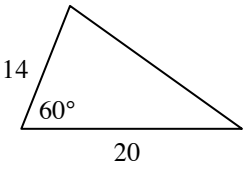

Two sides and an angle between them

d.

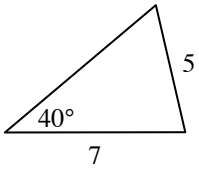

Two sides and an angle not between them

e.

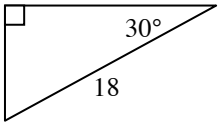

A right angle, another angle, and a side

f.

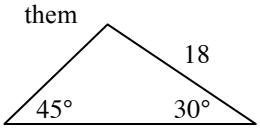

Two angles and a side not between them

g.

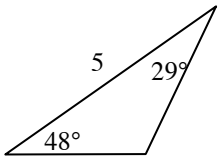

Two angles and a side between them

h.

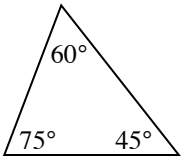

Three angles

© 2015 CPM Educational Program. All rights reserved.